Monday Maths

L.O: To divide by 2.

1 Complete the sentences.

a)

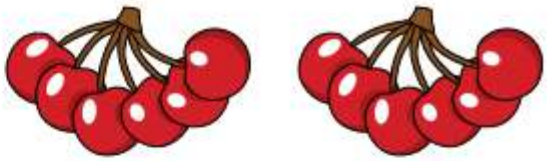

There are 12 cherries.

There are ☐ groups.

There are ☐ cherries in each group.

12 ÷ 2 = ☐ 2 × ☐ = 12

b)

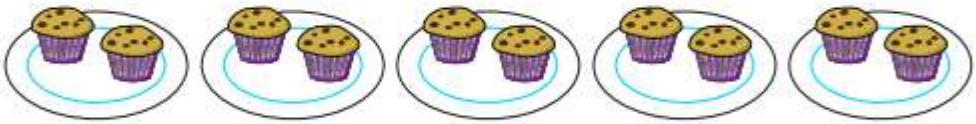

There are 10 muffins.

There are ☐ muffins in each group.

There are ☐ groups.

10 ÷ 2 = ☐ ☐ × 2 = 10

2 Complete the number sentences for each array.

a)

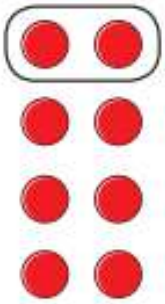

☐ × 2 = 8

8 ÷ 2 = ☐

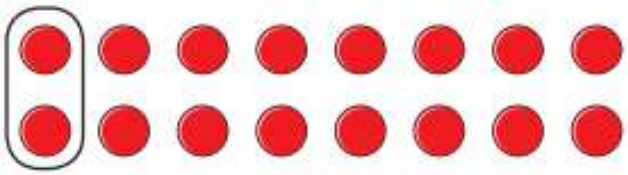

$\square \times 2 = 16$

$16 \div 2 = \square$

3

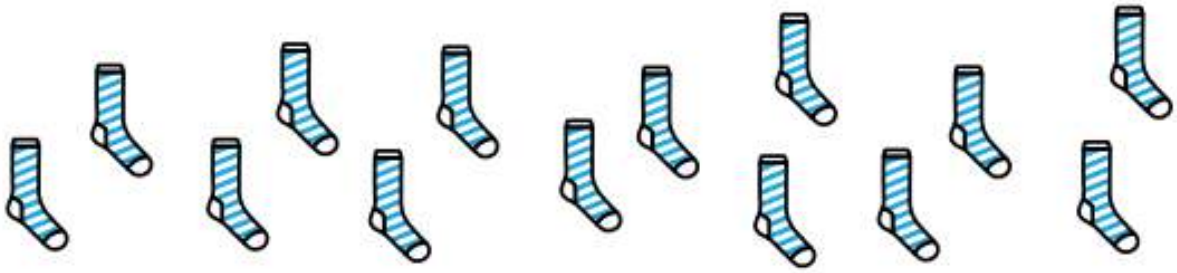

There are 14 socks.

Amir puts them in pairs.

a) How many pairs of socks does he have?

b) Complete the number sentence.

$\square \div \square = \square$

4 Use the number lines to complete the division sentences.

a)

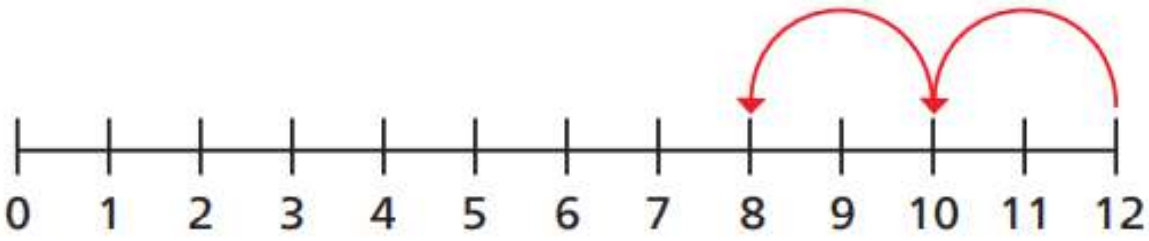

$12 \div 2 = \square$

b)

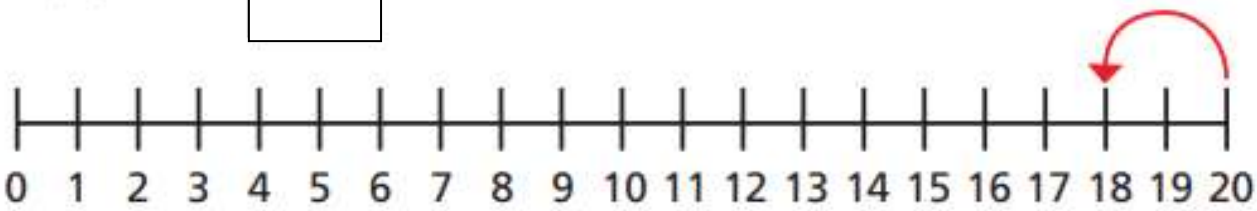

20 ÷ 2 = ☐

Is there another way to work this out?

5

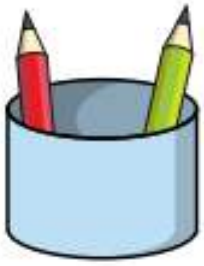

Alex has 22 pencils.

She puts them into pots.

Each pot has 2 pencils.

How many pots does Alex need?

You can use this box to work out your answer.

6

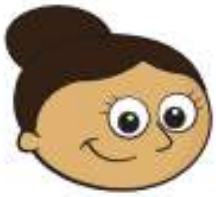

If I know my 2 times-table, I can use this to help me divide by 2

Do you agree with Dora?

You can use this box to explain your answer.

7 Work out the divisions.

a) 6 ÷ 2

b) 10 ÷ 2

c) 14 ÷ 2

d) 0 ÷ 2

e) ☐ ÷ 2 = 5

f) ☐ ÷ 2 = 6

g) ☐ ÷ 2 = 9

h) ☐ ÷ 2 = 11