Our Lady of Lourdes RC Primary School

...let your light shine!

Year One Maths Planning 11th January 2021

Weekly Focus: Place Value

	Activity
Monday	This week we are going to be thinking all about **Place Value to 30**. **Task 1:** Count forwards and backwards and write numbers to 20 (or 30 if you can!) in numerals and words. 0 1 2 3 4 5 6 7 8 9 10 11 12 13 14 15 16 17 18 19 20 21 22 23 24 25 26 27 28 29 30 **Task 2:** Fill in the missing numbers on the number tracks on page 2 of this document (Use the 0-30 number line to help you if you find it difficult). You do not have to print this page – just write in your work books – Good luck Year One!
Tuesday	**Task 1:** Can you read these number words to your families? **zero nine five two three six one four seven eight ten** **thirteen seventeen eleven twenty sixteen fourteen twelve eighteen fifteen nineteen** **Task 2:** Write the words in order in your books e.g. 0 = zero 1 = one Give teddy five cakes **Extra:** Can you read the numerals in this fun game: https://www.topmarks.co.uk/learning-to-count/teddy-numbers
Wednesday	**Task 1:** In your books write these numbers in words. **17 11 16 20 12 19 21 30** (you can do some extra ones if you like!) **Task 2:** Can you read the numerals in this fun game: https://www.sheppardsoftware.com/math/early-math/number-words-fruit-splat-game/ Match the numbers to their words – I know you will enjoy this very messy game!
Thursday	**Task 1:** How many? (See page 3 below) (a)How many spots? (b)How may counters in the tens frame? (c)How many unifix? Write the answers in your workbooks. **Task 2:** In your books draw the correct amount: **13 11 16 14 12 18 15 10** **e.g 11 =** ☺☺☺☺☺☺☺☺☺☺☺ (you can do some extra ones if you like!)
Friday	**Task 1:** Look carefully at the table. How many rolls are there – count them carefully. You can see that the numeral 20 has been filled in – so what word should be added to the last box? Write it in your workbook. **Task 2:** Look carefully at the table – in your books make your own table using these numbers and number words. (you can do some extra ones if you like

Don't forget to log on to Numbots every day! Who can collect the most coins?
Good luck everyone!

MATHEMATICS

Monday 0-30 Numberline

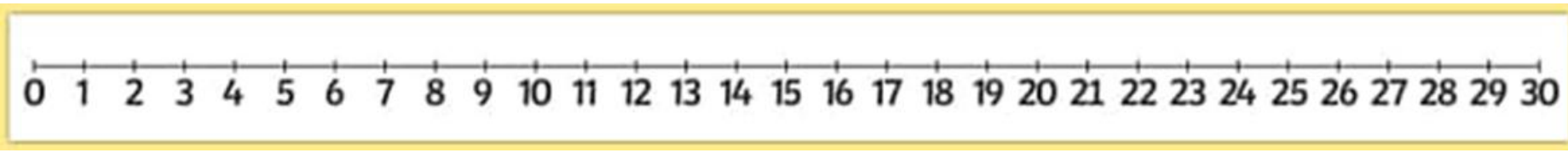

Complete the number tracks.

10	11	12							

			12	13					

18	17								

Thursday: How many?

a)

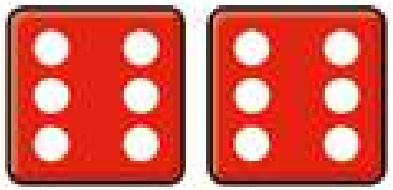

b)

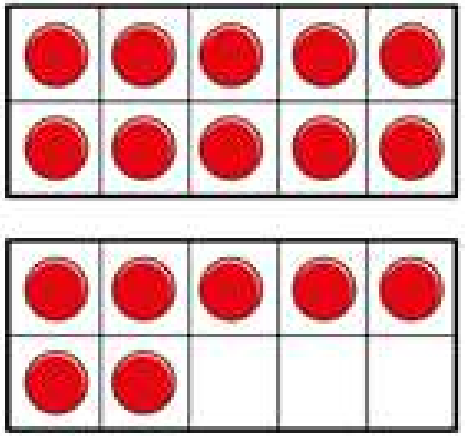

c)

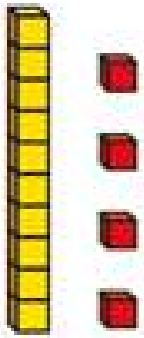

Friday: Complete the table

Task 1:

Picture	Numeral	Word
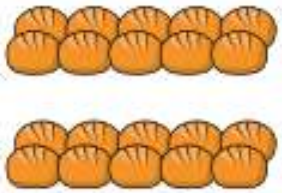	20	

Task 2:

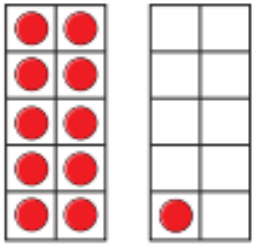		
	12	
		seventeen