Find change

1

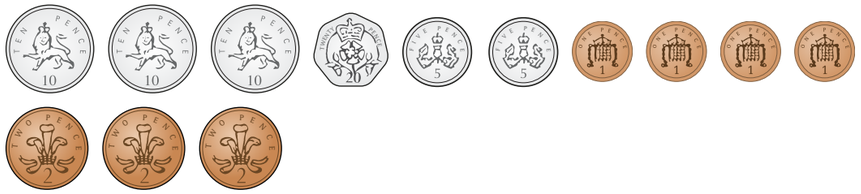

Dora has this money.

She spends 45p.

How much change does Dora get?

2

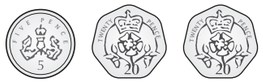

Tommy has this money.

He spends 41p.

How much change does Tommy get?

3

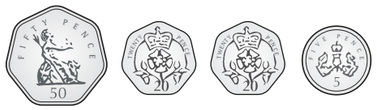

Alex has this money.

She spends 67p.

How much change does Alex get?

4 Nijah buys a lollipop for 15p.

She pays with a 50p coin.

How can we work out the change?

Circle the calculation.

15 – 50 **50 + 15** **15 + 50** **50 – 15**

Talk about it with a partner.

5

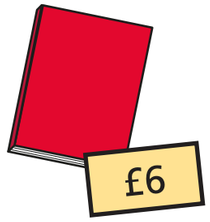

Annie buys this book.

She pays with a £10 note.

How much change does Annie get?

6

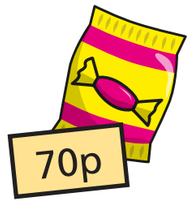

Dexter buys these sweets.

He gives the shopkeeper £1 and 83p.

How much change does Dexter get?

£ ☐ and ☐ p

© White Rose Maths 2019

7 Whitney, Jack and Amir each have £1

a) Whitney buys a bottle of water for 70p.

How much change does Whitney get?

b) Jack buys a box of raisins for 67p.

How much change does Jack get?

c) Amir buys a bottle of milk for 91p.

How much change does Amir get?

d) How did you work out your answers?

8

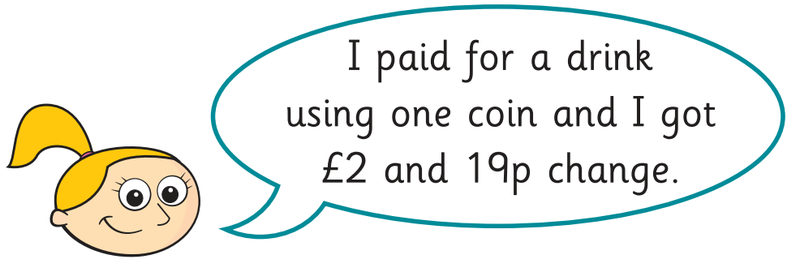

Eva is wrong. How do we know?

9

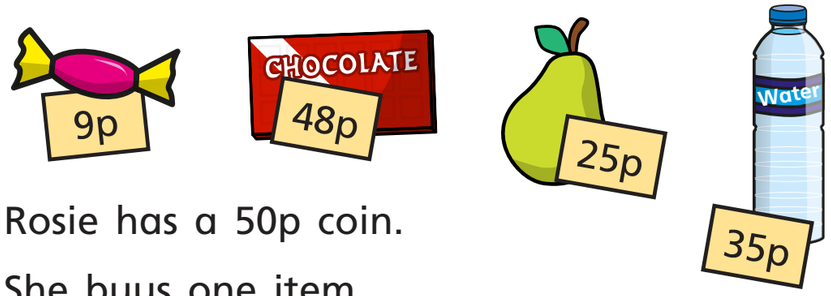

Rosie and Tom buy some of these items.

a) Rosie has a 50p coin.

She buys one item.

Rosie's change is all silver coins and one of them is a 20p.

What did Rosie buy? _____

How do you know?

b) Tom has £1

What items could he buy?

_____

_____

How much change will he get?

© White Rose Maths 2019