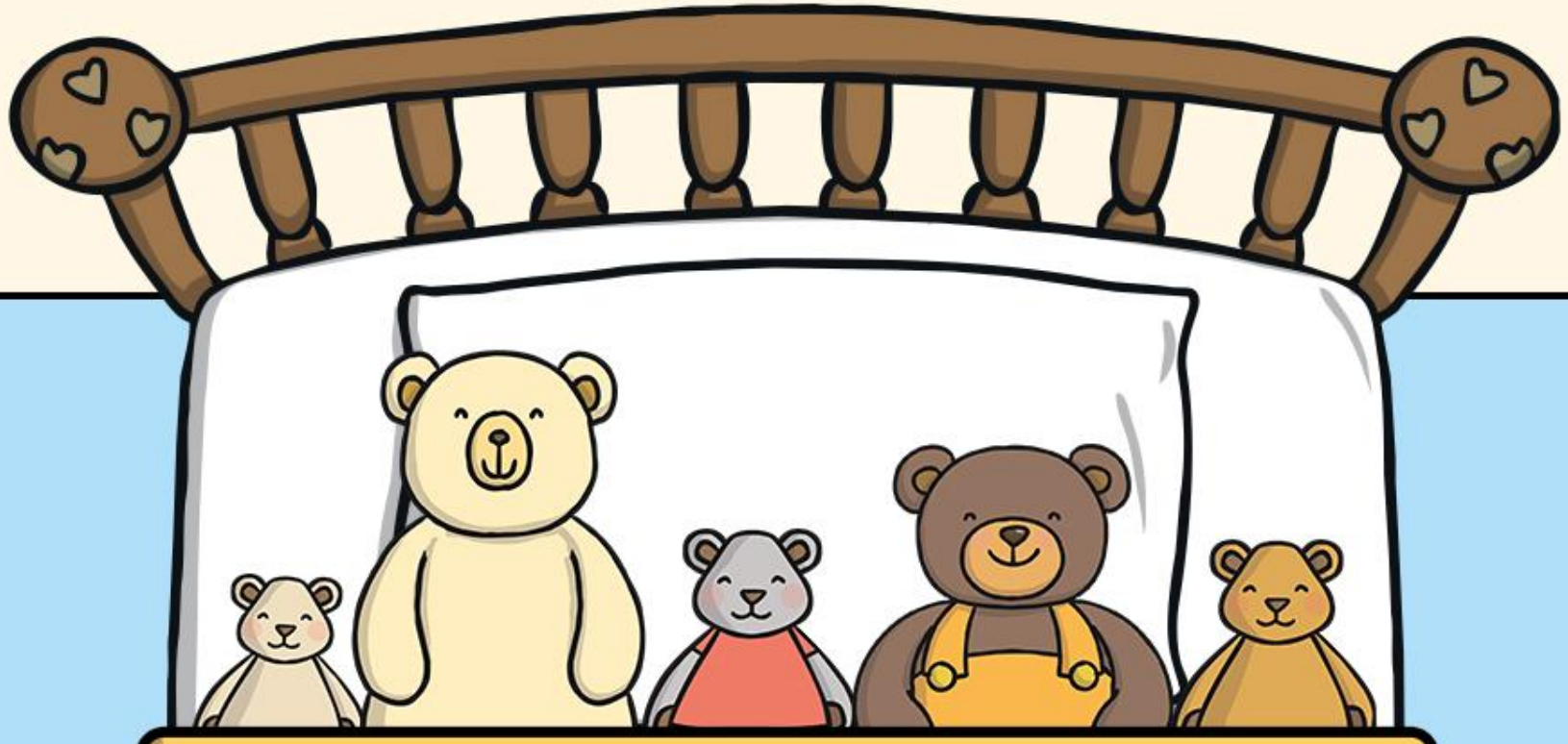

Five in a Bed

Number Bonds to 5

twinkl

twinkl
Quality Standard Approved

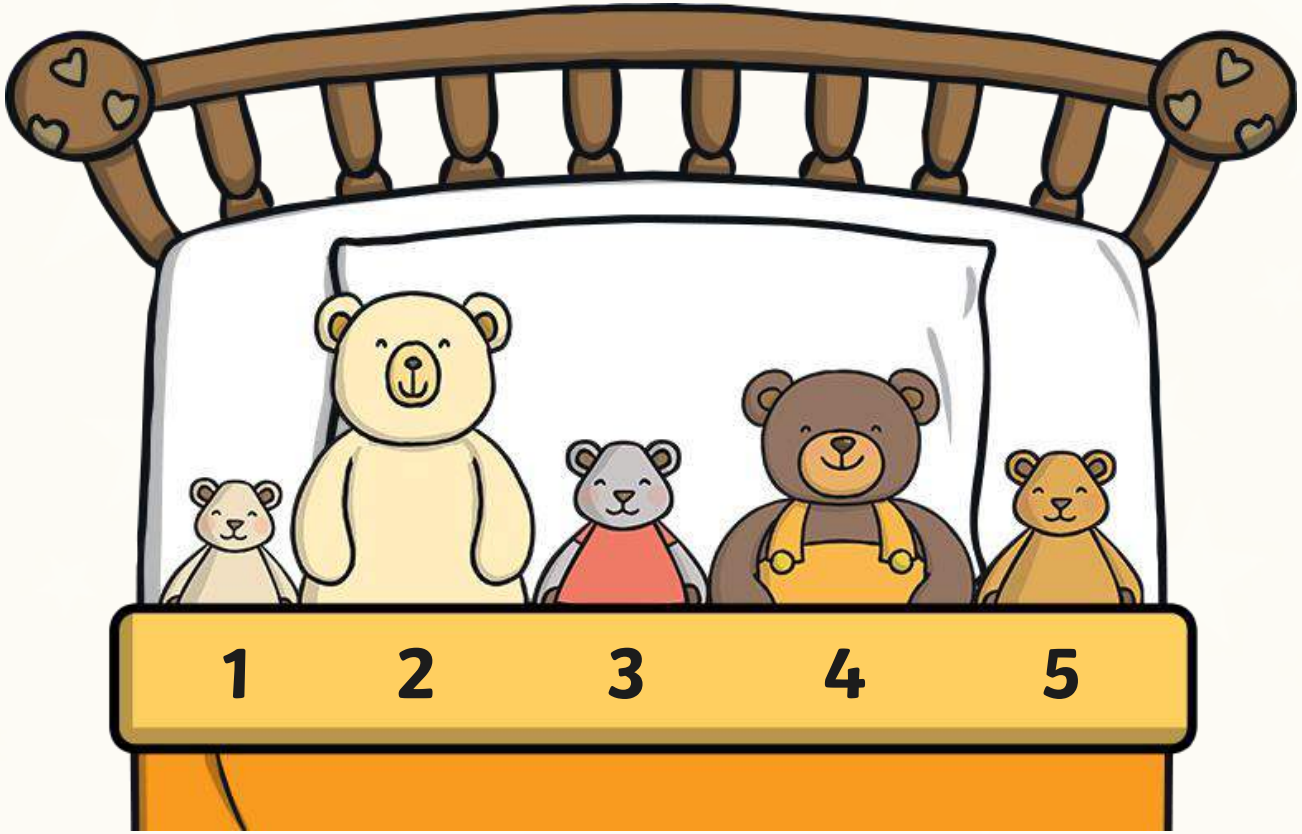

How many teddy bears are there in the bed?

There are 5 teddy bears in the bed.

twinkl.com

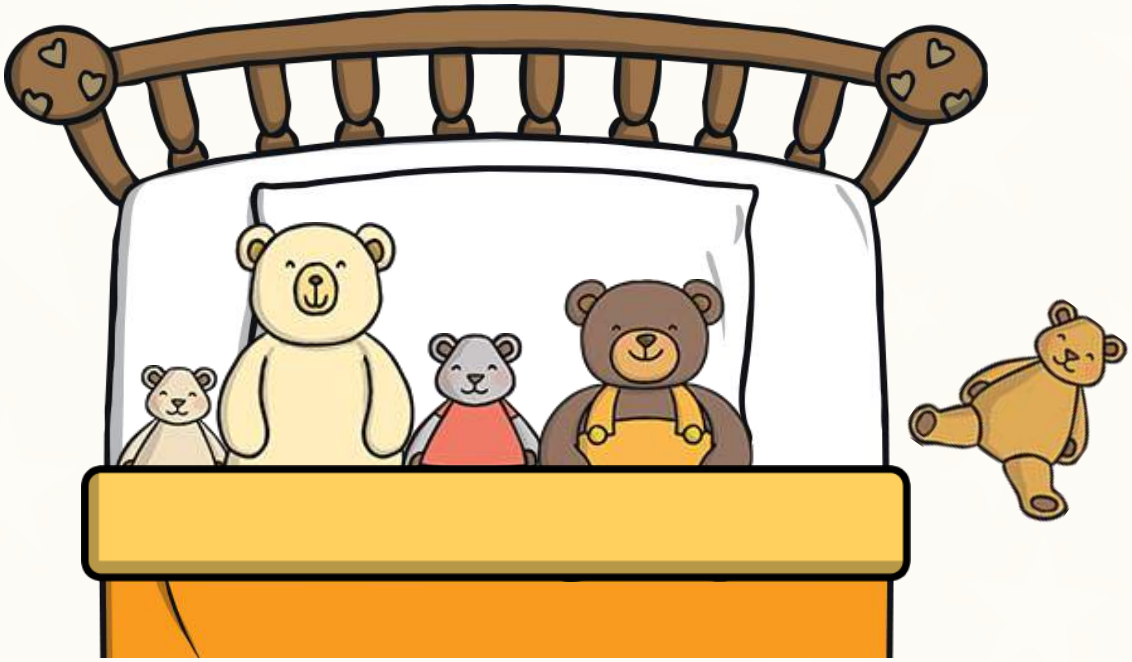

The teddy bears have rolled over and a teddy bear has fallen out of bed!

There are 4 teddy bears in the bed and 1 teddy bear has fallen out.
There are 5 teddy bears altogether.

$$4 + 1 = 5$$

twinkl.com

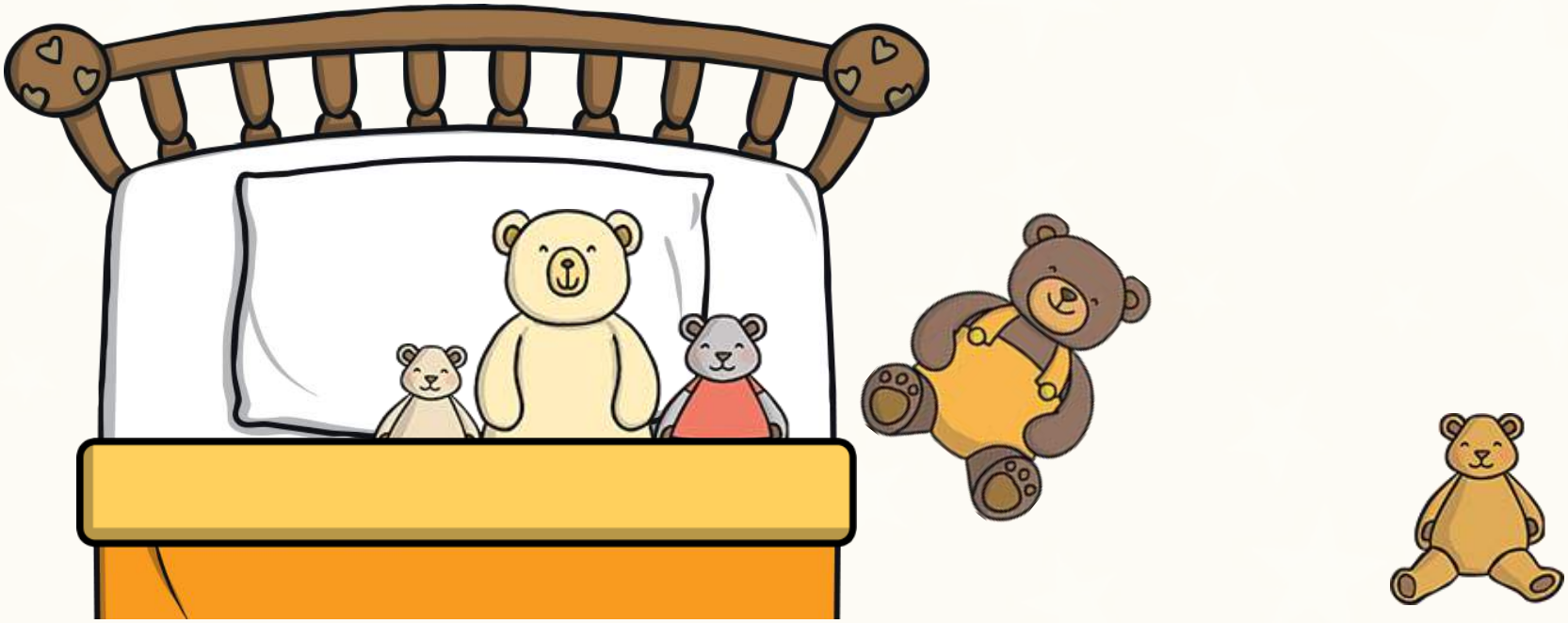

The teddy bears have rolled over and a teddy bear has fallen out of bed!

There are 3 teddy bears in the bed and 2 teddy bears have fallen out.
There are 5 teddy bears altogether.

3 + 2 = 5

twinkl.com

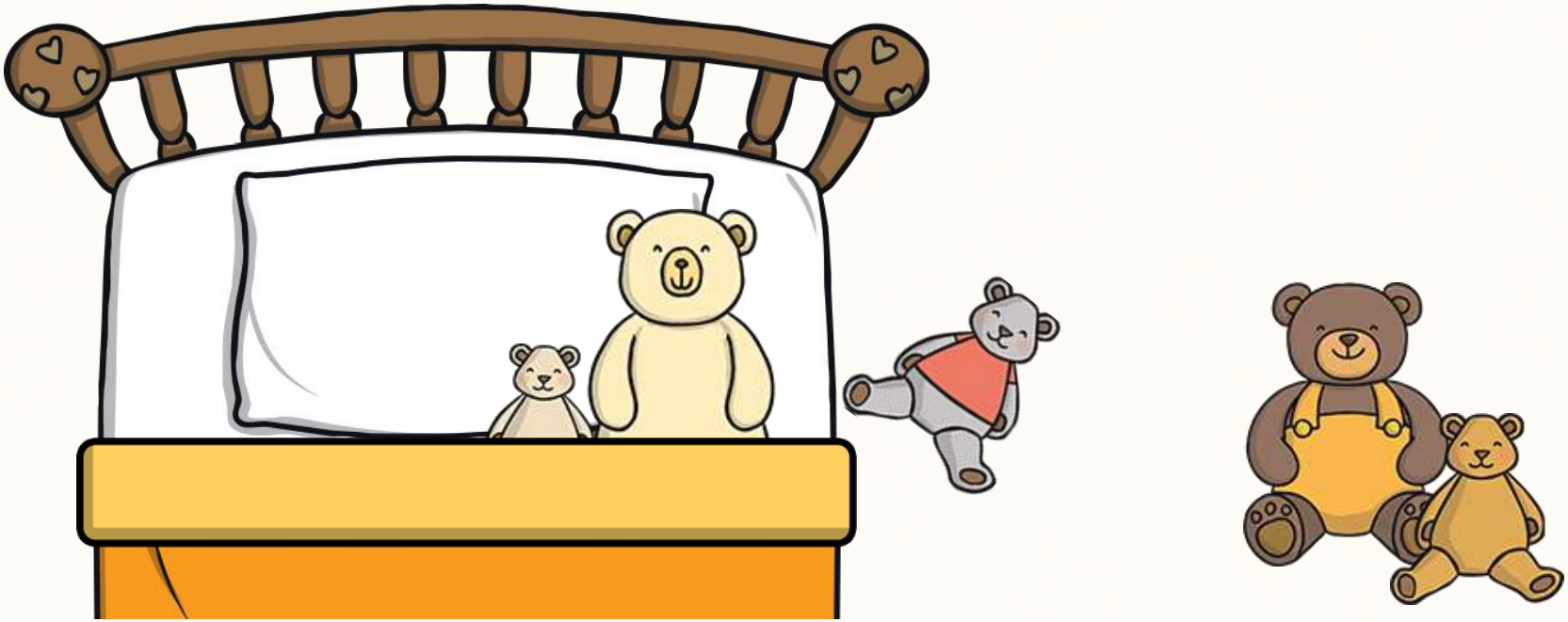

The teddy bears have rolled over and a teddy bear has fallen out of bed!

There are 2 teddy bears in the bed and 3 teddy bears have fallen out.
There are 5 teddy bears altogether.

2 + 3 = 5

twinkl.com

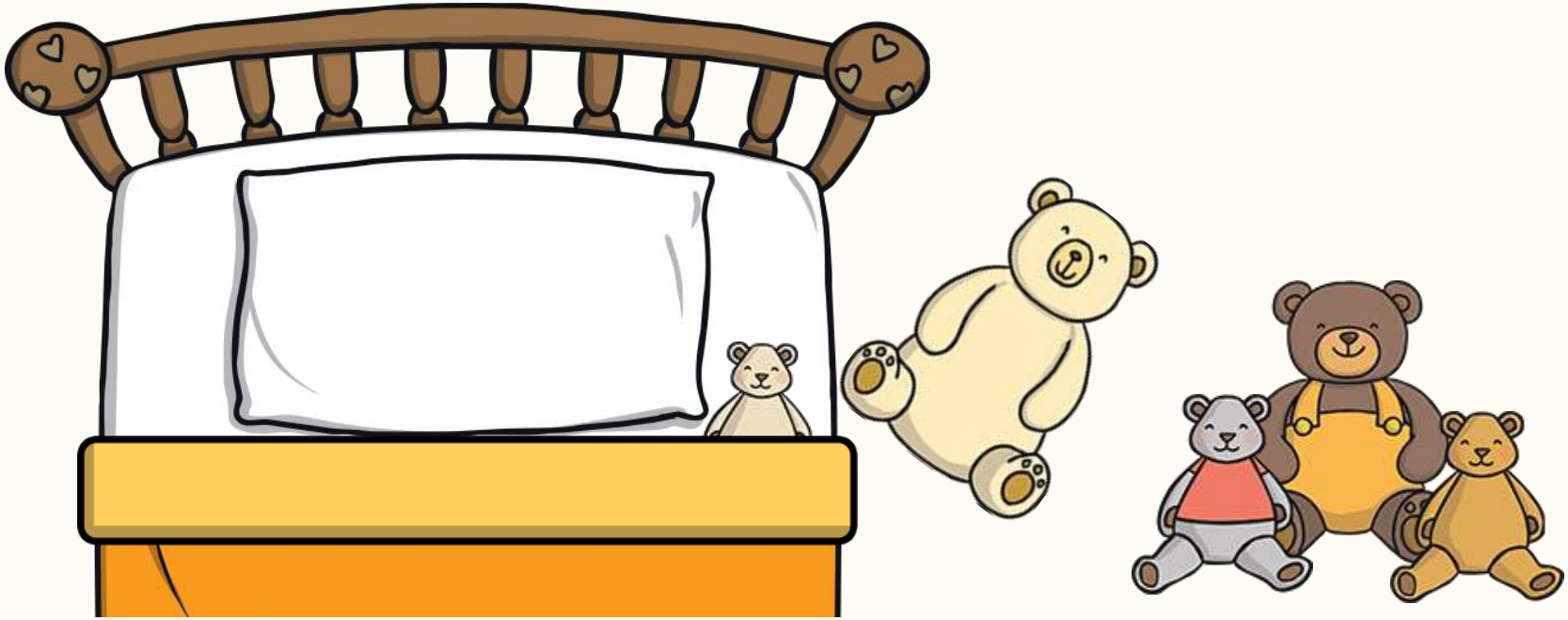

The teddy bears have rolled over and a teddy bear has fallen out of bed!

There is 1 teddy bear in the bed and 4 teddy bears have fallen out.
There are 5 teddy bears altogether.

$$1 + 4 = 5$$

twinkl.com

Read the number bonds. Can you show the different ways of making 5 using your fingers?

5 + 0 = 5	2 + 3 = 5
4 + 1 = 5	1 + 4 = 5
3 + 2 = 5	0 + 5 = 5

twinkl.com