Poppy Bonds to 10

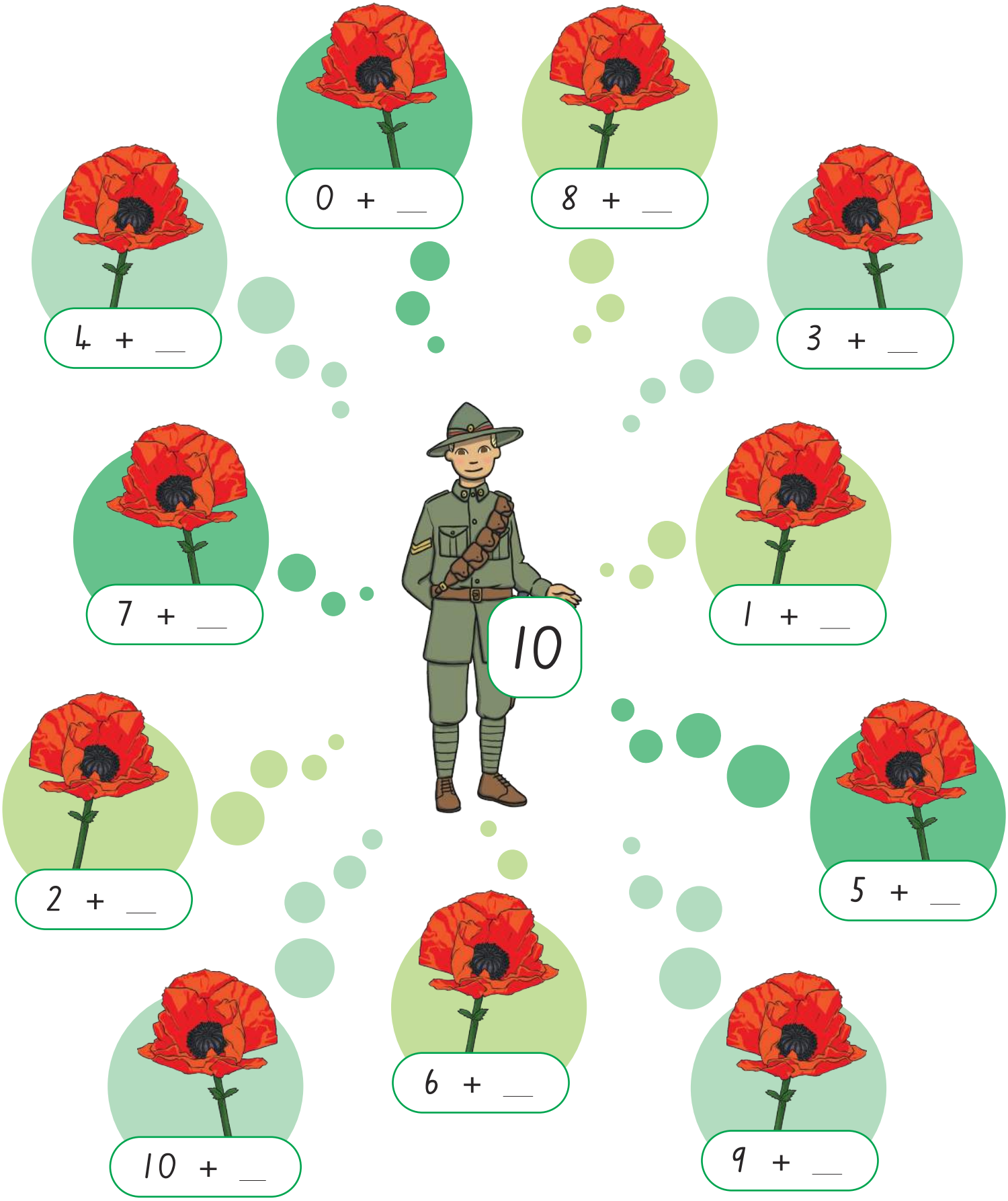

Write in the missing number to make each poppy equal 10.